Bronze

1.

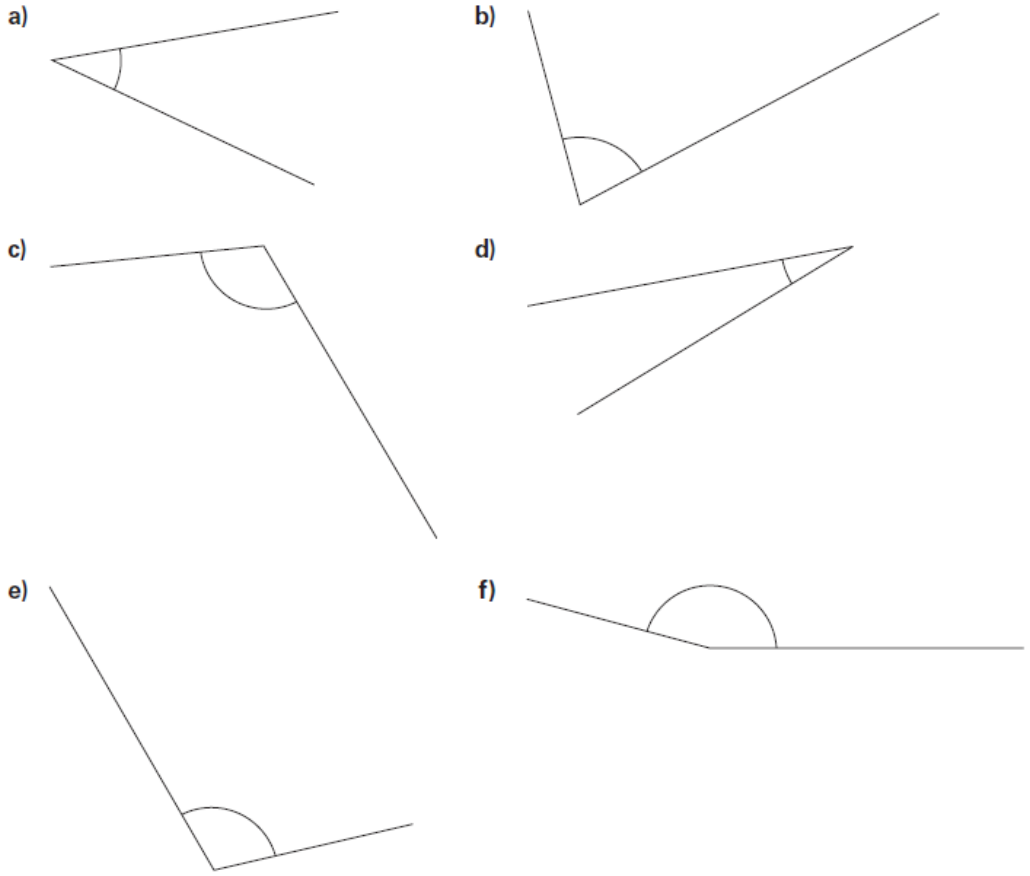

Use your protractor to measure the following angles:

2. Under each angle above, write the name of each angle: acute or obtuse.

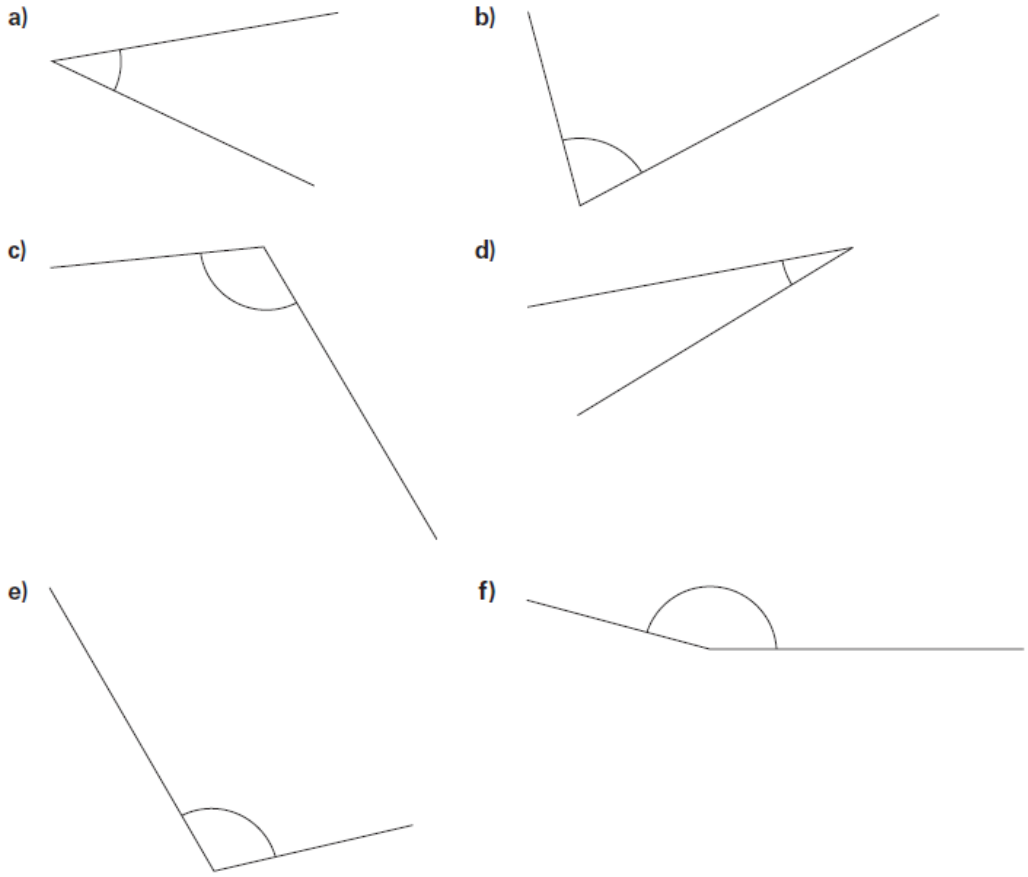

Silver - Use your protractor to measure the following angles. Then, write the name of each angle.

2.

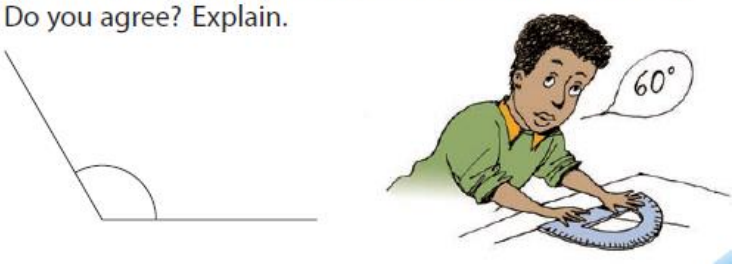

A student measured this angle and said it measured 60°.
Do you agree? Explain.

3 Use your protractor to draw angles of these measurements:

a. 20°
b. 70°
c. 50°
d. 120°
e. 140°
f. 170°

Gold - Estimate the measurement of each angle. Then, measure the angle using your protractor.

a)

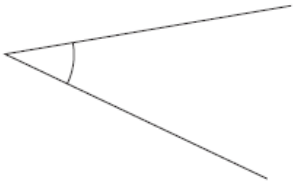

b)

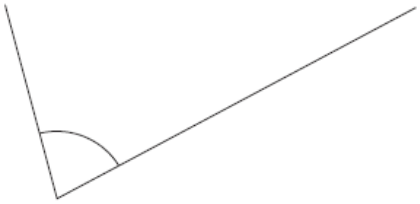

c)

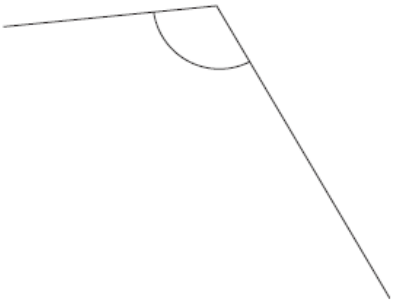

d)

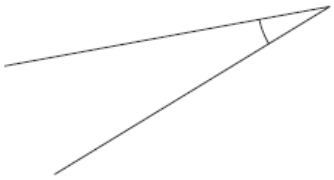

e)

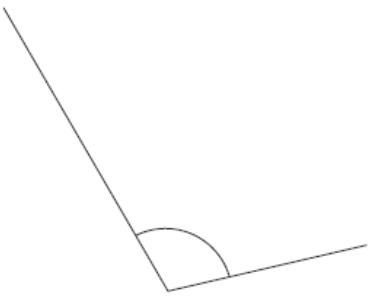

f)

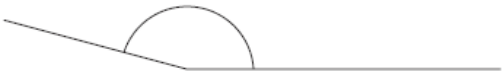

'g)

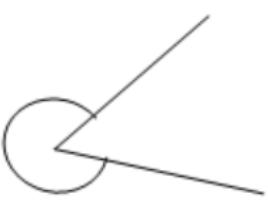

2.

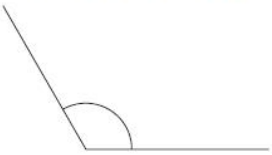

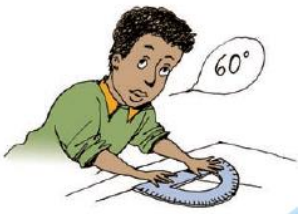

A student measured this angle and said it measured 60°.
Do you agree? Explain.

3. Use your protractor to draw angles of these measurements in your book:

a. 25°
b. 72°
c. 56°
d. 123°
e. 146°
f. 172°