L.O I can identify if a shape has a right angle

Shape	Name	Does your shape have a right angle? If it does how many?
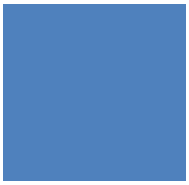	_____	
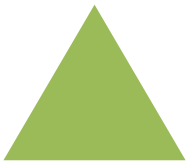	_____	
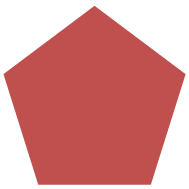	_____	
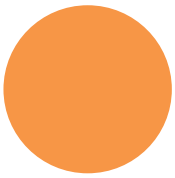	_____	
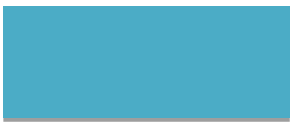	_____	
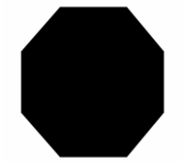	_____	

Circle	Rectangle	Square	Triangle	Pentagon	Octagon